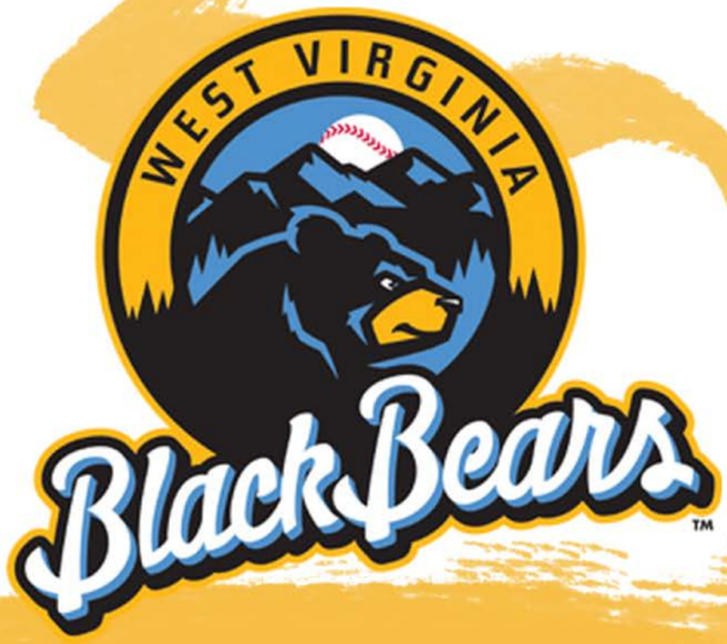

ACTIVITY BOOKLET

BALLPARK MATH

No Black Bears game is complete without peanuts, cracker jacks and other tasty treats! Using the concession stand prices, calculate the total amount needed to buy each delicious combo.

$2.00	$3.00	$3.50	$4.00
$5.00	$1.00	$2.50	$3.00

CONCESSION STAND PRICES

1. 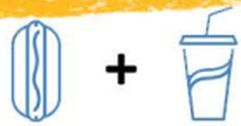

2. 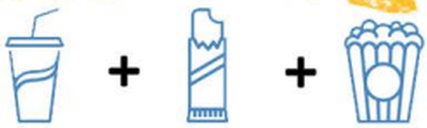

3. 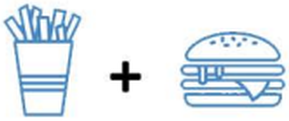

4. 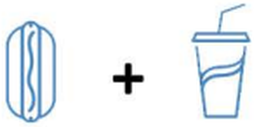

5. 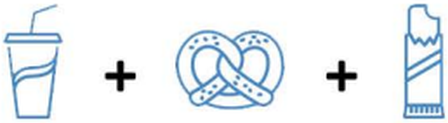

6. 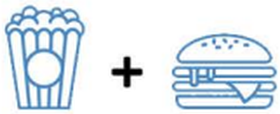

7. 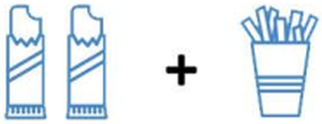

8. 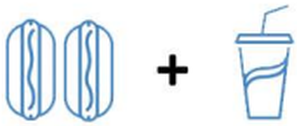

9. 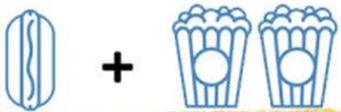

10. 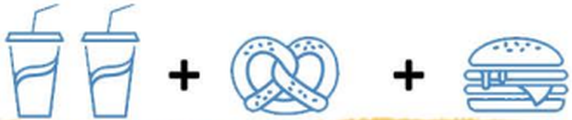

ANSWERS: 1) $4.50 2) $6.50 3) $9.00 4) $4.50 5) $6.50 6) $8.00 7) $6.00 8) $6.50 9) $8.00 10) $13.00

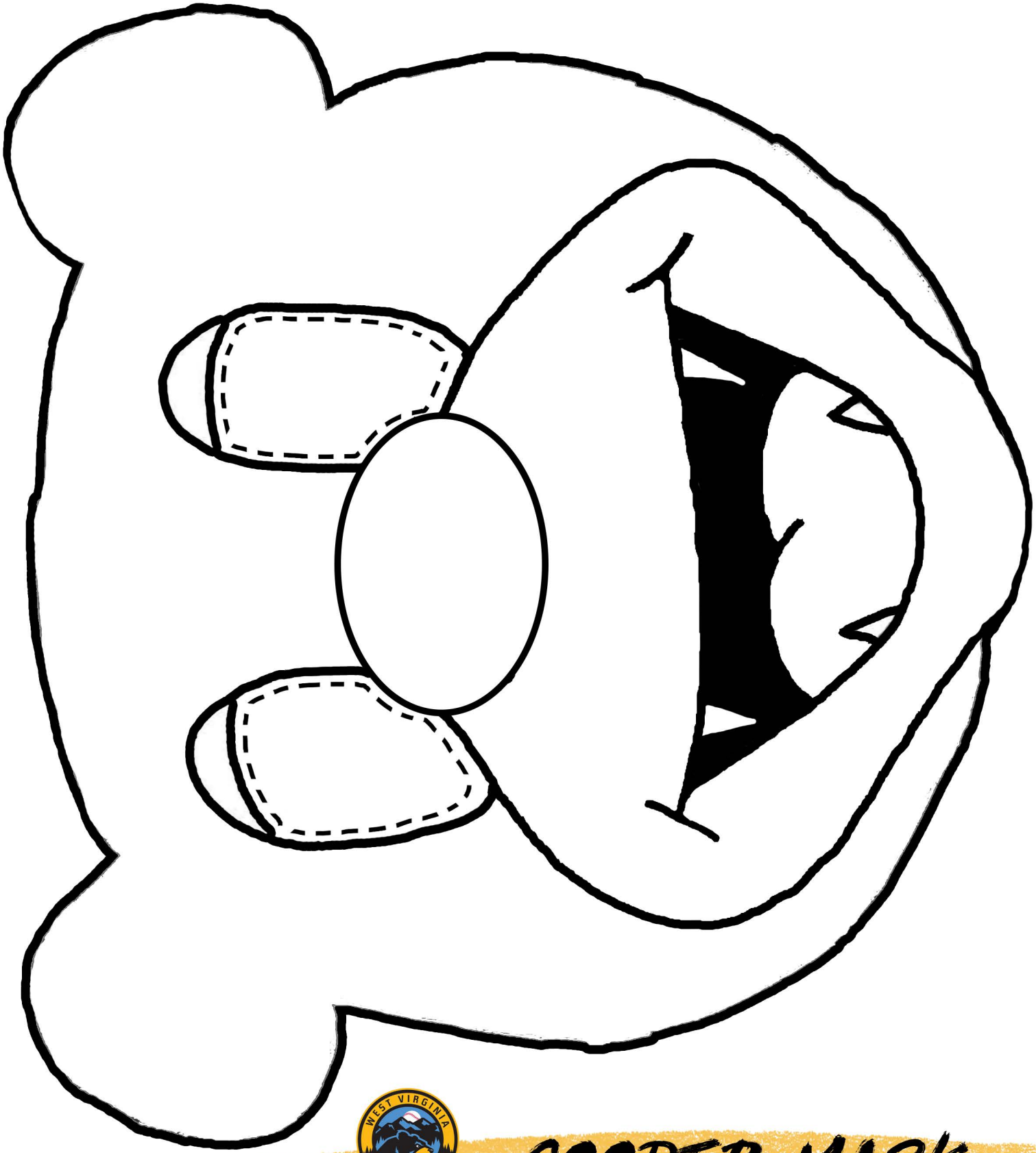

COOPER MASK

MAZE CRAZE

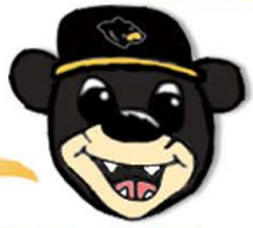

ENTER HERE

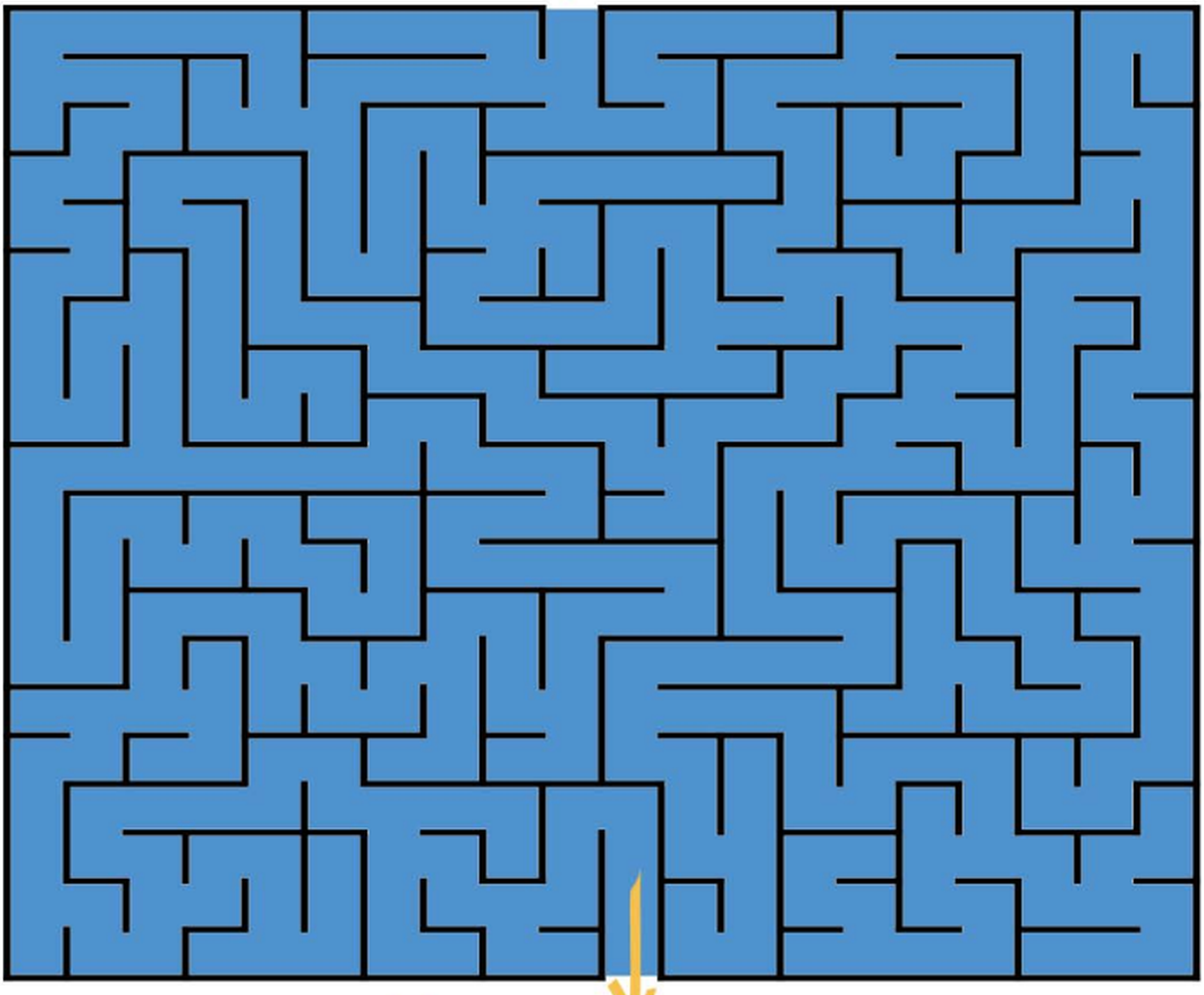

BEARS DEN TEAM STORE

COOPER WANTS TO BUY A NEW CAP IN THE BEARS DEN TEAM STORE. CAN YOU HELP GUIDE HIM THROUGH THE CONCOURSE MAZE?

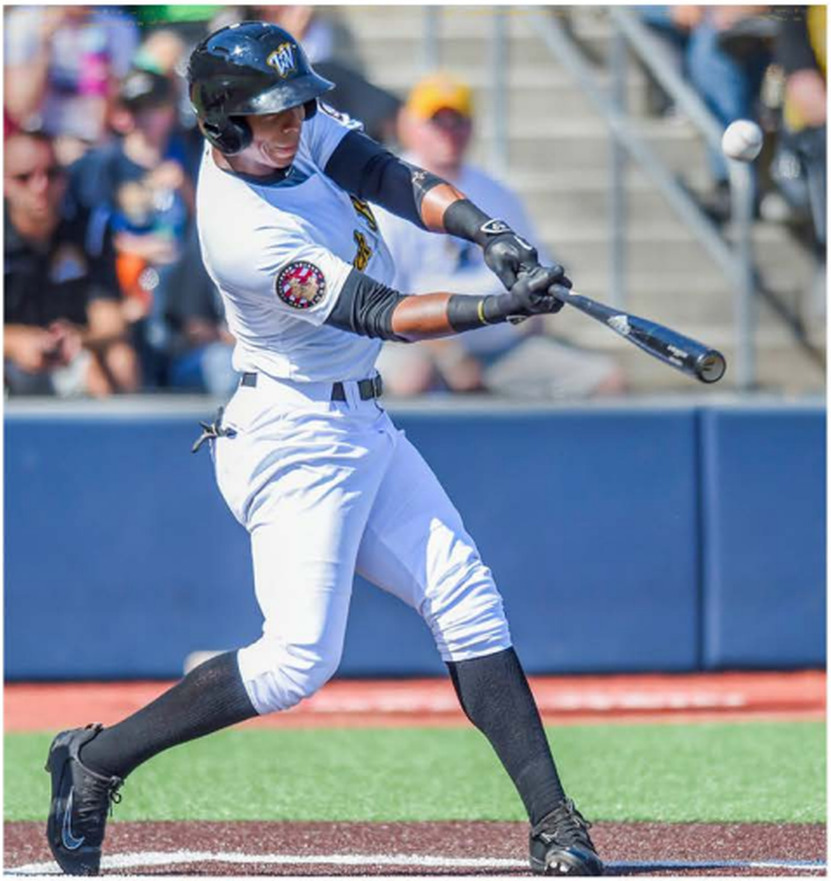

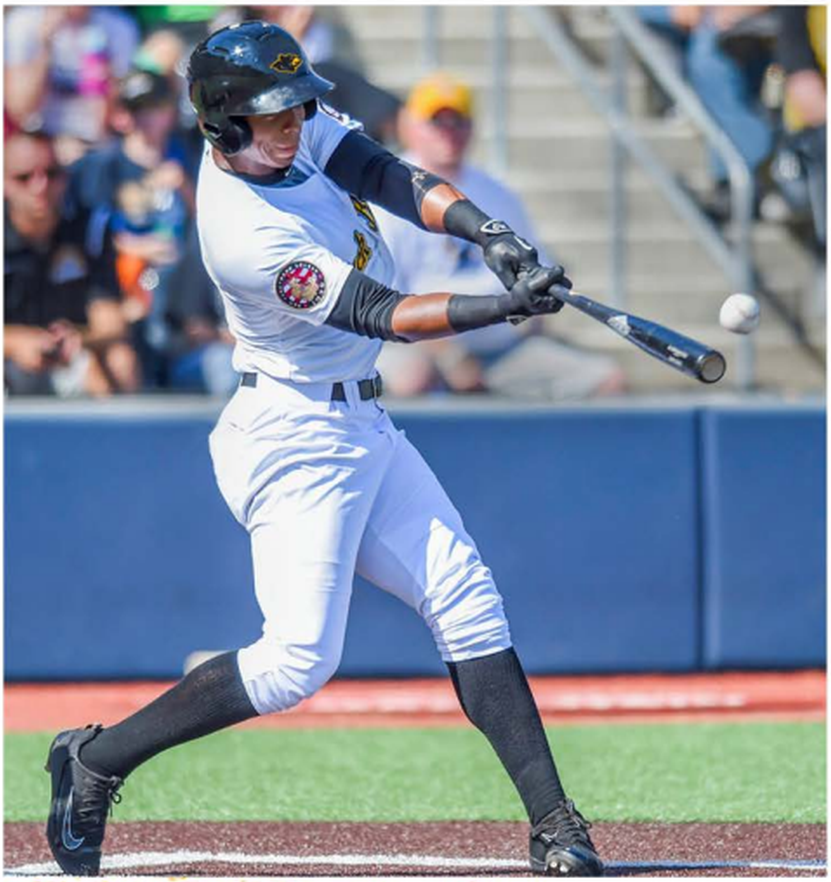

Can you spot the 5 DIFFERENCES between the two photos?

WEST VIRGINIA BlackBears™

SPOT THE DIFFERENCES

BALLPARK MATH

In preparation for the upcoming season, Cooper is tasked with calculating some team statistics. From the data, help Cooper answer the questions below.

West Virginia Black Bears				
Year	Games Played	Wins	Losses	Finish
2015	76	42	34	2nd Place
2016	76	38	38	3rd Place
2017	75	40	35	3rd Place
2018	76	32	44	5th Place
2019	76	40	36	2nd Place

1. The West Virginia Black Bears have won 192 games out of 379 games played in the last five seasons. What is their overall winning percentage?

2. How many combined games did the Black Bears win in 2015 and 2016? How many combined games did they lose? What was their combined winning percentage for the two seasons?

3. Last season, the Black Bears won 40 out of 76 games. How many more games did they win than lose? What was their winning percentage for 2019?

4. If the Black Bears play 76 games this season, how many games do they need to win to have a winning percentage of 75%?

ANSWERS: 1) 51% 2) 80 wins; 72 losses; 53% 3) 4 more; 53% 4) 76 x 0.75 = 57 games

CREATE-A-ROLL

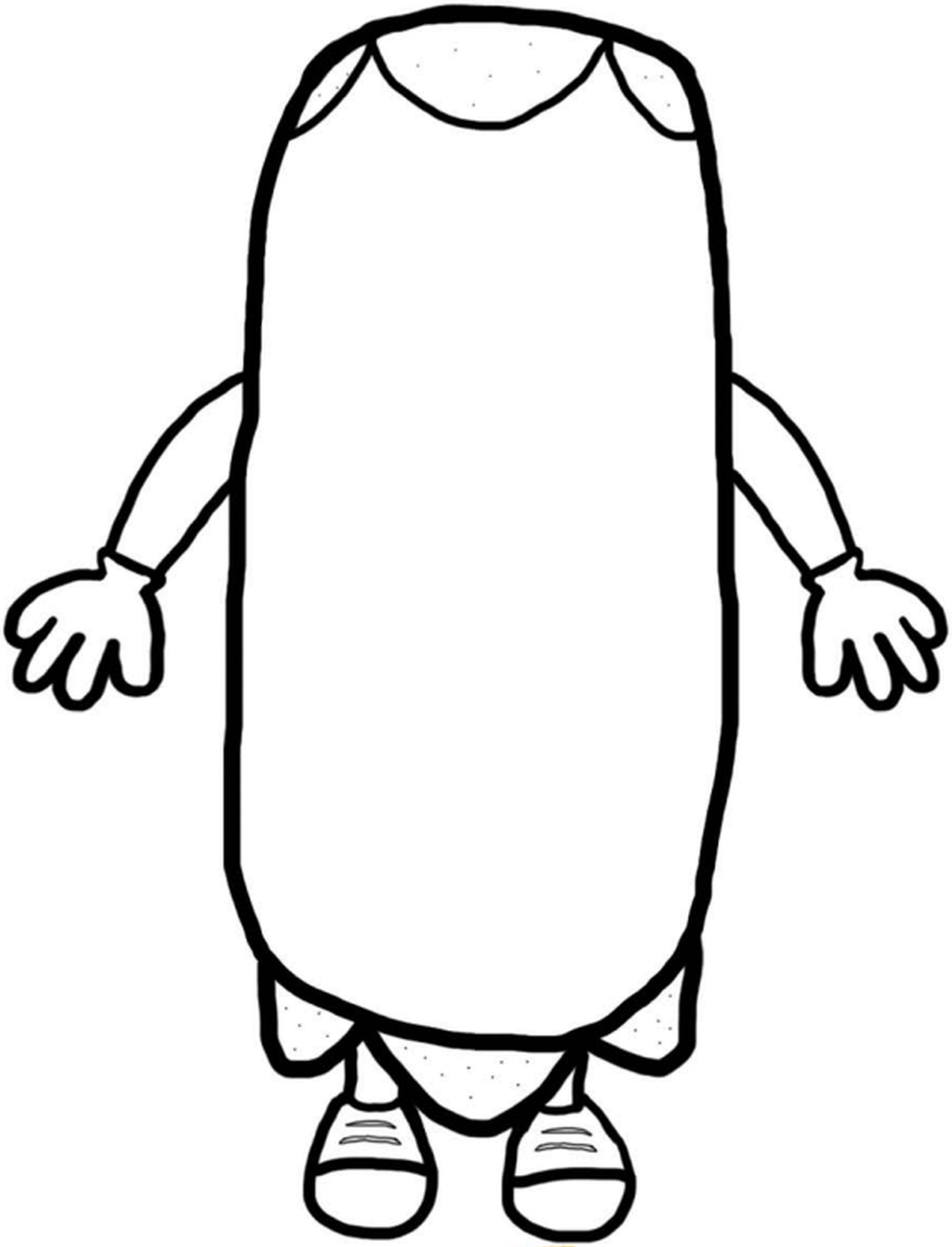

WHICH INGREDIENTS CREATE THE ULTIMATE RACING PEPPERONI ROLL?
YOU CHOOSE! DESIGN YOUR OWN RACING ROLL.

WORD SEARCH

					N	L	C	D	W				
			K	E	R	N	P	Q	I	T	O		
		M	Z	F	X	E	C	U	B	N	F	N	
	P	A	Z	H	H	O	W	A	V	D	G	U	A
	S	D	O	T	D	A	J	C	T	X	N	E	M
H	W	O	V	C	O	A	C	H	W	C	G	X	R	F
Q	G	C	S	L	I	D	I	N	G	F	H	Z	R	S
F	L	U	N	O	U	T	F	I	E	L	D	I	F	T
Y	O	M	C	F	Z	U	P	A	T	T	Y	Y	N	C
F	V	J	H	O	T	P	E	P	P	E	R	L	O	G
	E	Z	C	T	J	P	I	T	C	H	I	N	G	
	V	E	P	A	I	S	L	E	Y	Z	J	O	C	
		E	H	A	N	K	Y	U	P	A	P	G		
			B	D	A	V	E	I	E	P	E			
					R	R	O	R	A					

WORD BANK

CATCHING
COACH
DAVE
DINGERS
GLOVE
HANK
HOT PEPPER
OUTFIELD
PAISLEY
PATTY
PITCHING
SLIDING

MAD LIBS #2

Create your own ballpark tale by having someone fill in the blanks without looking. Then read the story back together!

It was an exciting day at Mon County Ballpark. Double-Stuffed Dave _____ (VERB) happily though the clubhouse. It was finally time for Friday Night Fireworks! Dave was _____ (ADVERB) as he rushed to the concourse to find a seat. In his hurry, Dave nearly knocked over _____ (YOUR NAME). "Be careful, Dave!" _____ (YOUR NAME) exclaimed. "I'm sorry, I'm just so _____ (ADVERB). Fireworks are my favorite!" Dave shouted. "I've been counting down for _____ (NUMBER) days!" He tip-toed around a _____ (NOUN) carrying _____ (FOOD) as he took his seat. Dave waited anxiously. Finally, the videoboard flashed and countdown began. 3...2...1...

Dave _____ (VERB) as the sky behind the centerfield wall turned _____ (COLOR) with the flash of fireworks. Bright red and green lights filled the night as the fireworks boomed overhead. Dave sighed. It was truly an exciting day.

WEST VIRGINIA BlackBears™

PUZZLE SOLUTIONS

MAZE CRAZE

SOLUTION

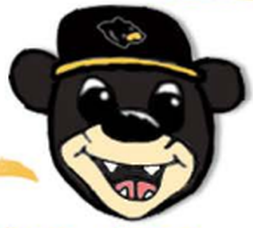

ENTER HERE

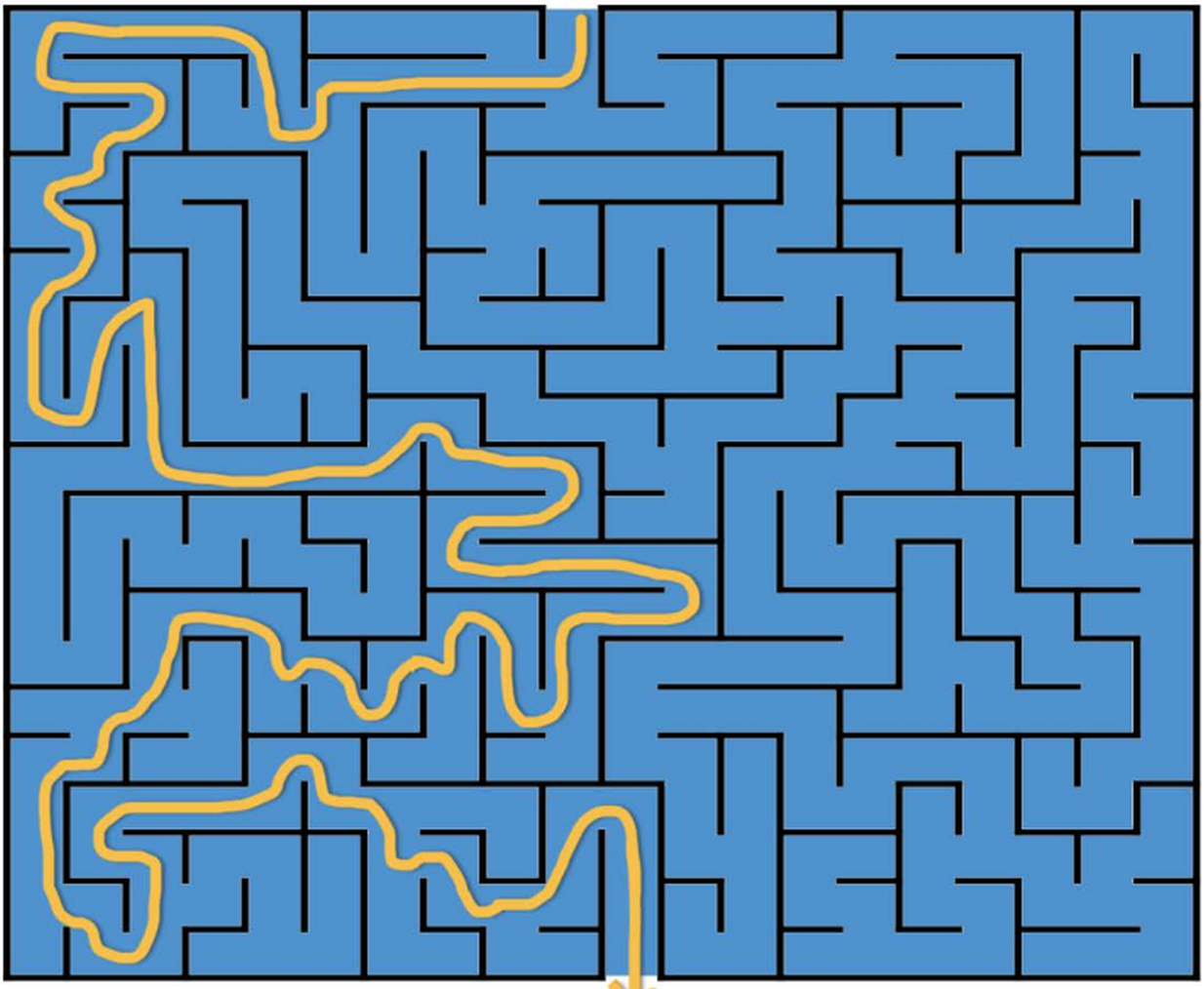

BEARS DEN TEAM STORE

COOPER WANTS TO BUY A NEW CAP IN THE BEARS DEN TEAM STORE. CAN YOU HELP GUIDE HIM THROUGH THE CONCOURSE MAZE?

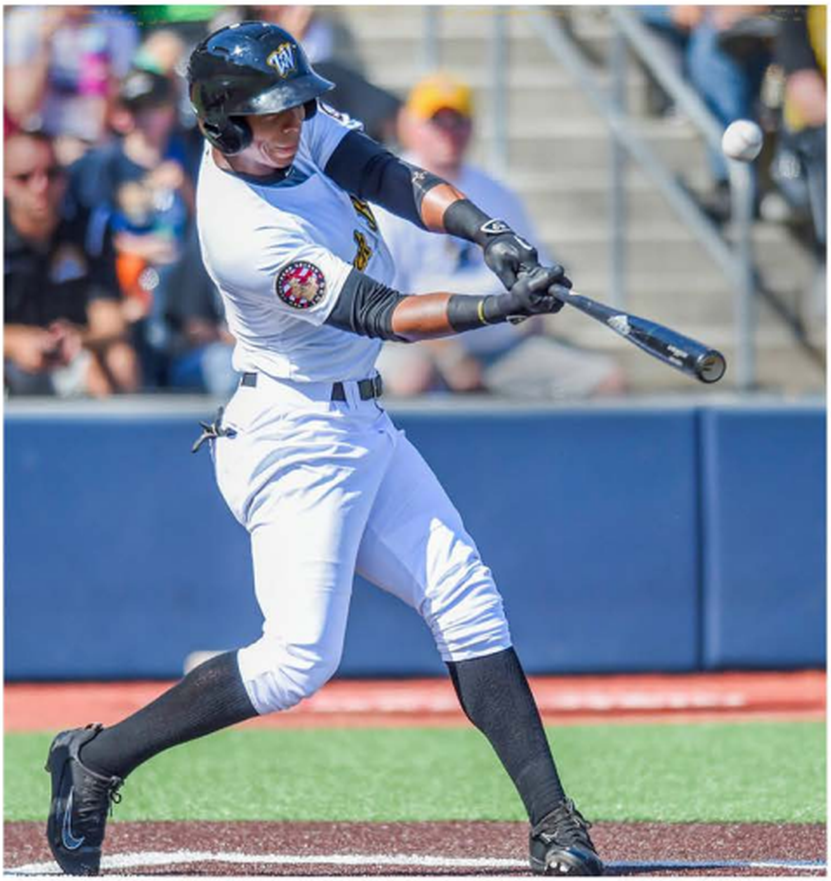

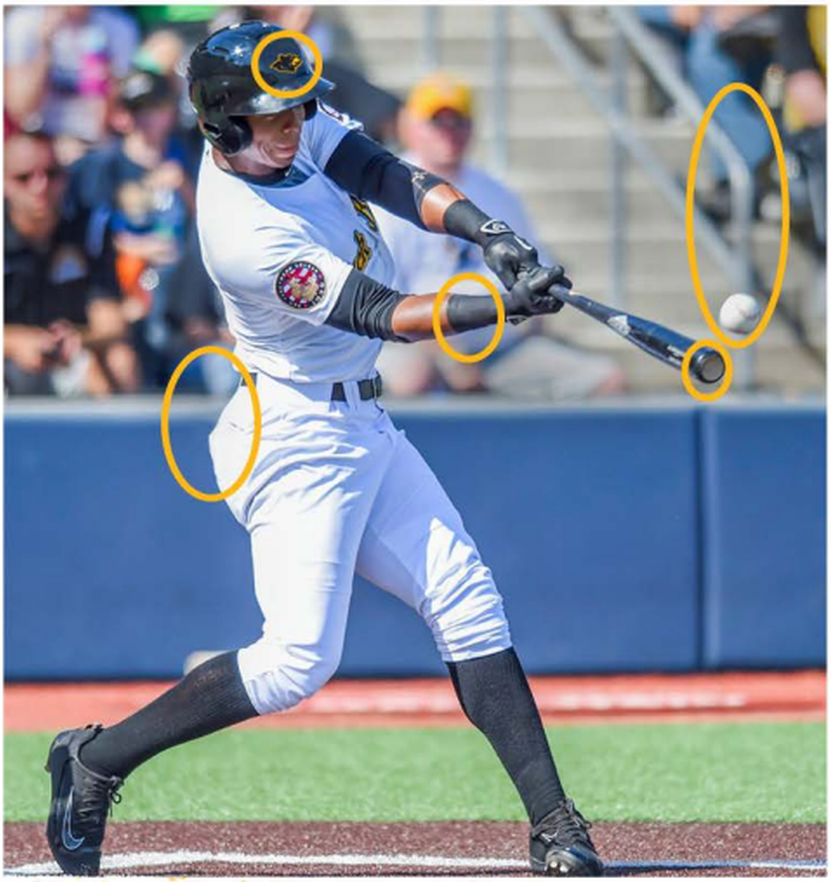

Can you spot the 5 DIFFERENCES between the two photos?

WEST VIRGINIA BlackBears™

SPOT THE DIFFERENCES

SOLUTION

WORD SEARCH

SOLUTION

				N	L	C	D	W				
		K	E	R	N	P	Q	I	T	O		
	M	Z	F	X	E	C	U	B	N	F	N	
P	A	Z	H	H	O	W	A	V	D	G	U	A
S	D	O	T	D	A	J	C	T	X	N	E	M
H W	O	V	C	O	A	C	H	W	C	G	X	R F
Q G	C	S	L	I	D	I	N	G	F	H	Z	R S
F L	U	N	O	U	T	F	I	E	L	D	I	F T
Y O	M	C	F	Z	U	P	A	T	T	Y	Y	N C
F V	J	H	O	T	P	E	P	P	E	R	L	O G
E	Z	C	T	J	P	I	T	C	H	I	N	G
V	E	P	A	I	S	L	E	Y	Z	J	O	C
	E	H	A	N	K	Y	U	P	A	P	G	
		B	D	A	V	E	I	E	P	E		
				R	R	O	R	A				

WORD BANK

CATCHING
COACH
DAVE
DINGERS
GLOVE
HANK
HOT PEPPER
OUTFIELD
PAISLEY
PATTY
PITCHING
SLIDING